NAME _____ DATE _____

DIFFERENT COINS AND THEIR VALUES

Use the fewest number of coins to make a given value.

1) Show 35 cents two ways. Use the fewest possible coins on the right below.

a)

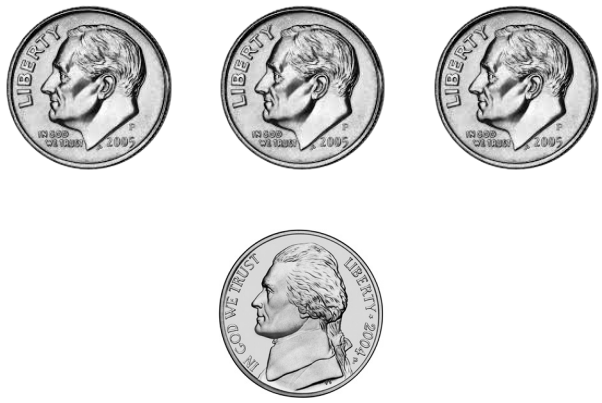

b) Fewest coins

2) Show 46 cents two ways. Use the fewest possible coins on the right below.

a)

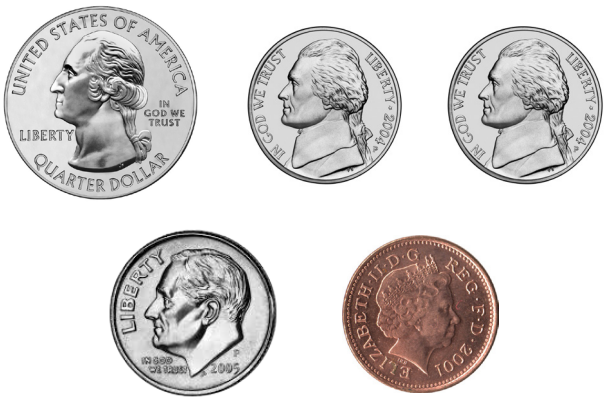

b) Fewest coins

3) Show 73 cents two ways. Use the fewest possible coins on the right below.

a)

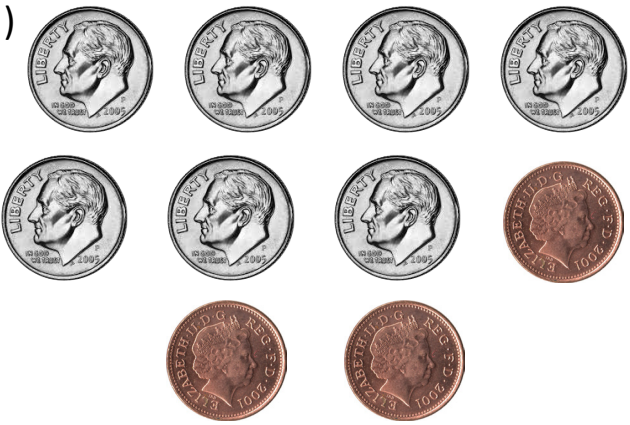

b) Fewest coins

edubuzzkids.com © 2015. All Rights Reserved.